Y1 Quick start

Finish the number sequence.

100, 95, 90 _____ , _____, _____

20, 22, 24, 26, _____, _____, _____

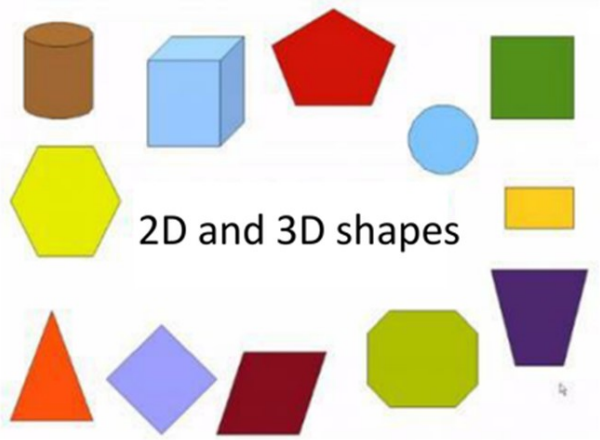

Circle all 2d shapes with 4 corners.

Find **a quarter of**....

4	8	12

Find the **missing** numbers

50		60
100	99	

Y1 Quick start

Finish the number sequence.

90, 89, 88, _____ , _____, _____

6, 8, 10, 12, _____, _____, _____

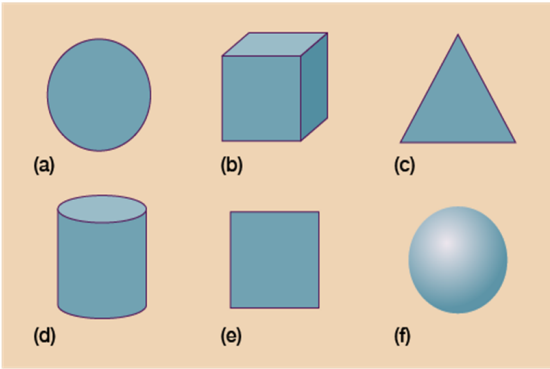

Write down 5 differences between the shapes.

Write the matching bond to 10 (4 + 6 = 10).

5	7	10

Find **10 less than**....

23	51	75

Y1 Quick start

Finish the number sequence.

12, 13, 14, _____ , _____, _____

61, 62, 63, 64, _____, _____, _____

Write **two fewer** than….

10	20	30

Find the **missing numbers**

34	35	
50	52	

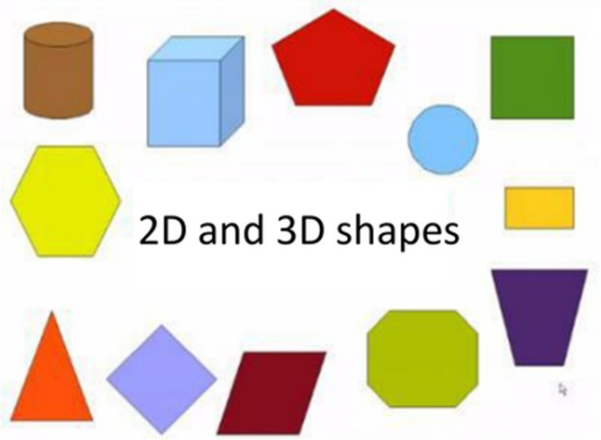

John says there is no difference between 2d and 3d shapes. **Prove him wrong.**

Y1 Quick start

Finish the number sequence.

9, 12, 15, _____ , _____, _____

45, 40, 35, _____, _____, _____

Draw a line in the box with a length of:

Line 1: 3cm	**Line 2: 5cm**

Find the **missing numbers:**

14		18
21		23

Write the matching pairs to 10!

4	
6	
1	
9	
10	
7	
3	
2	

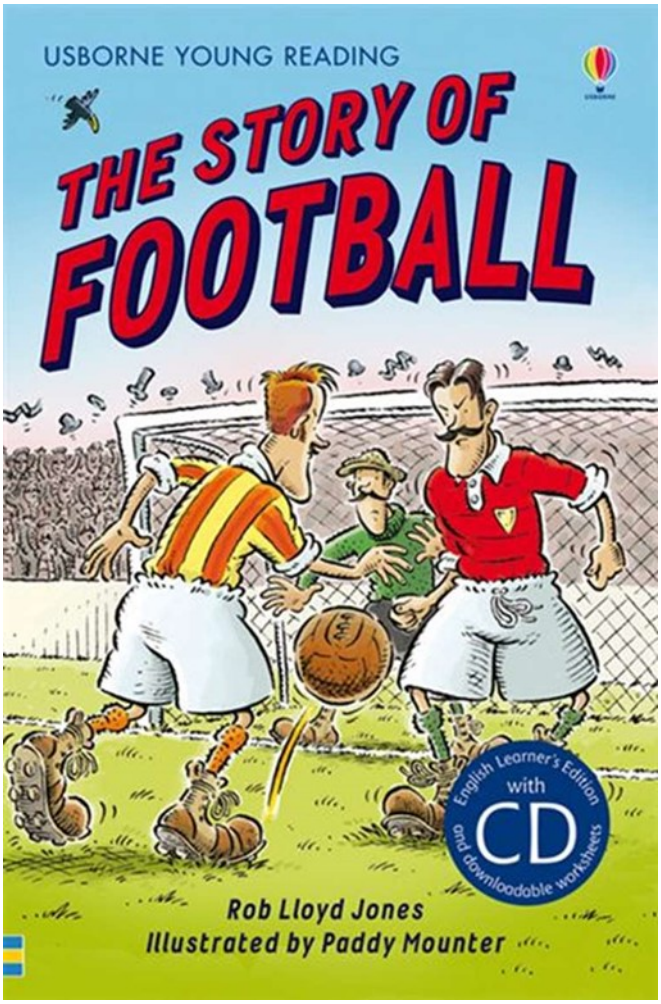

Model Text: History of Football. You will need to do a bit of researching for this text using the internet.

I would like you to use Google to

Writing Task:

10 facts about what football was like before it was really famous!

Make the facts interesting, fun and creative using the magic of Google to do so!

Science: Keep a Weather Chart for a full Week - Temperature and Description this time!

Last week I had you drawing the weather, but this week can you write down the temperature and a short sentence about the weather. Have fun!

Monday	Tuesday	Wednesday
Thursday	Friday	Saturday/ Sunday

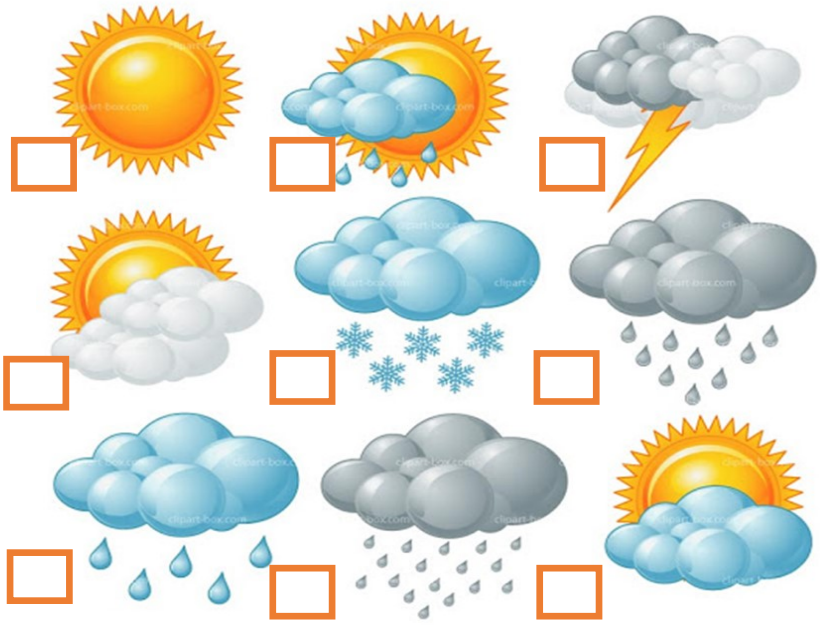

Tick which weather you saw this week (like last week):

We are learning to answer comprehension questions about The Lighthouse Keeper's Lunch by Rhonda and David Armitage

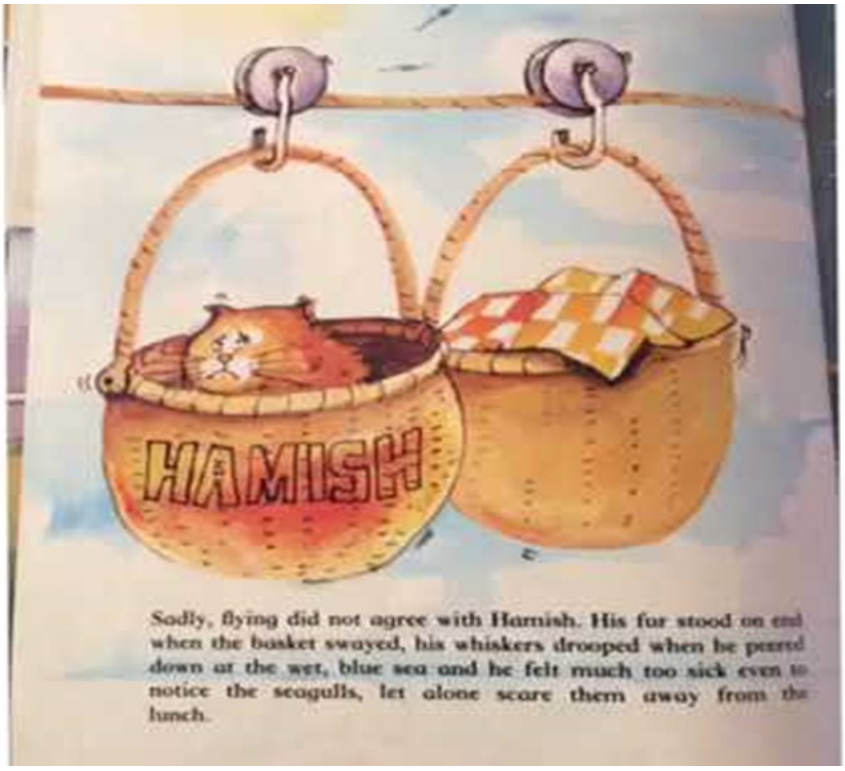

	True	False
Hamish the cat looks happy about being the basket.		
The other basket has the Lighthouse		
Hamish the cat is grey and the basket is made out of		

Questions

(1) True or False?

Year 1 Alien and Real Word Task

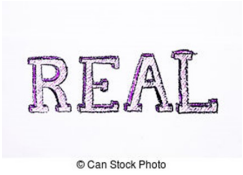

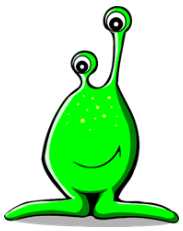

Task: Read the word and decide whether it is alien or real.

Word	Real	Alien
spoon		
grater		
yewn		
strupe		
phones		
town		
grook		

How many of these words can you read?

Y1 Word	/ when read	Y1 Word	/ when read
he		so	
me		was	
she		his	
be		has	
I		your	
they		laughed	
the		everyone	
are		everything	