Quick Start Date _____

1. Which is bigger?

1/3 or 13/15

4/5 or 4/6

75% or 3/4

2. 3.45 + 107 + 3956 =

3. 4/6 x 2/4 = ____

4. 2/6 + 2/3 = ____

5. 25% of £60.00 = ____

6. 50 % of 80m = ___

7. 90% of 660kg = _____

8. Order the fractions

1/2 4/6 1/3 9/12

Fractions	Decimals	Percentages
1/10		
	0.2	
1/4		
		30%
2/5		
1/2	0.5	50%
		60%
	0.7	
		75%
8/10		
	0.9	
1/1		

Quick Start Date _____

1. Which is bigger?

1/3 or 13/15

4/5 or 4/6

75% or 3/4

2. 3.45 + 107 + 3956 =

3. 4/6 x 2/4 = ____

4. 2/6 + 2/3 = ____

5. 25% of £60.00 = ____

6. 50 % of 80m = ___

7. 90% of 660kg = _____

8. Order the fractions

1/2 4/6 1/3 9/12

Fractions	Decimals	Percentages
1/10		
	0.2	
1/4		
		30%
2/5		
1/2	0.5	50%
		60%
	0.7	
		75%
8/10		
	0.9	
1/1		

Quick Start Date _____

1. Which is bigger?

4/5 or 5/7

1 2/3 or 2/4

50% or 1/4

2. 5.15 + 9071 + 8956 =

3. 1/6 x 5/7 = ____

4. 1/3 + 4/9 = ____

5. 25% of £80.00 = ____

6. 50 % of 40m = ___

7. 10% of 920kg = _____

8. Order the fractions

1/2 5/6 2/3 5/12

9. For every 2 apples there are 20 oranges. If a box contains 5 apples, how many oranges will there be? _____

10. A class contains 30 pupils, for every 9 boys there are 1 girl. How many boys are there in total? ____How many girls? _____

11. A square has a perimeter of 16m. What is the length of each side?

12. Convert the following:

150m = _____ cm 19L = _____ml

102m = _____cm 8000g = _____kg

18mm = _____cm 8km = _____ m

Quick Start Date _____

1. Which is bigger?

4/5 or 5/7

1 2/3 or 2/4

50% or 1/4

2. 5.15 + 9071 + 8956 =

3. 1/6 x 5/7 = ____

4. 1/3 + 4/9 = ____

5. 25% of £80.00 = ____

6. 50 % of 40m = ___

7. 10% of 920kg = _____

8. Order the fractions

1/2 5/6 2/3 5/12

9. For every 2 apples there are 20 oranges. If a box contains 5 apples, how many oranges will there be? _____

10. A class contains 30 pupils, for every 9 boys there are 1 girl. How many boys are there in total? ____How many girls? _____

11. A square has a perimeter of 16m. What is the length of each side?

12. Convert the following:

150m = _____ cm 19L = _____ml

102m = _____cm 8000g = _____kg

18mm = _____cm 8km = _____ m

Quick Start Date _____

1. 3.6 ÷ 6 = ____
2. 12.26 ÷ 4 = ____
3. 12 1/3 x 4 = _____
4. 5.15 + 9071 + 8956 = ____
5. 14 x ____ = 14000
6. ____ x 20 = 2600
7. 80 x ____ = 6400
8. 11 x 4 2/3 = _____
9.

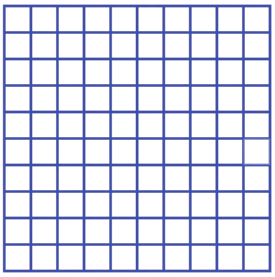

Colour in 30% in blue.

What is this as a fraction?

10 . Colour in 12% in red. What is this as a fraction?

9. For every 6 apples there are 4 oranges. If a box contains 12 apples, how many oranges will there be? _____
10. A class contains 60 pupils, for every 9 boys there are 1 girl. How many boys are there in total? ____How many girls? _____
11. A square has a perimeter of 32m. What is the length of each side?
12. Convert the following:

156m = _____ cm 18L = _____ml

12m = _____cm 6000g = _____kg

180mm = _____cm 9km = _____ m

Quick Start Date _____

1. 3.6 ÷ 6 = ____
2. 12.26 ÷ 4 = ____
3. 12 1/3 x 4 = _____
4. 5.15 + 9071 + 8956 = ____
5. 14 x ____ = 14000
6. ____ x 20 = 2600
7. 80 x ____ = 6400
8. 11 x 4 2/3 = _____
9.

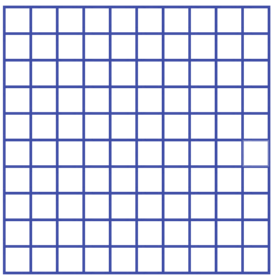

Colour in 30% in blue.

What is this as a fraction?

10 . Colour in 12% in red. What is this as a fraction?

9. For every 6 apples there are 4 oranges. If a box contains 12 apples, how many oranges will there be? _____
10. A class contains 60 pupils, for every 9 boys there are 1 girl. How many boys are there in total? ____How many girls? _____
11. A square has a perimeter of 32m. What is the length of each side?
12. Convert the following:

156m = _____ cm 18L = _____ml

12m = _____cm 6000g = _____kg

180mm = _____cm 9km = _____ m

Quick Start Date _____

1. In a bag of apples, there 2 green and 4 red.

If there were 32 apples, how many would be green?

2. Two numbers make 1. One of the numbers is 0.456. What is the other number? _____

3. 3/4 5/8 6/12 7/16

_____< _____ < _____

4. Join the dots to make a quadrilateral with 3 acute angles.

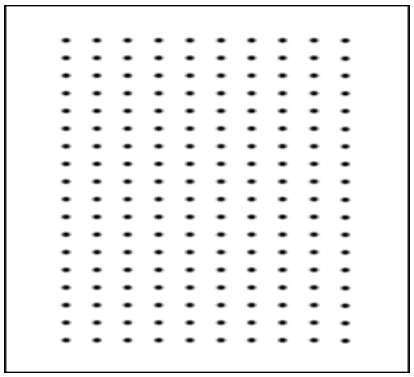

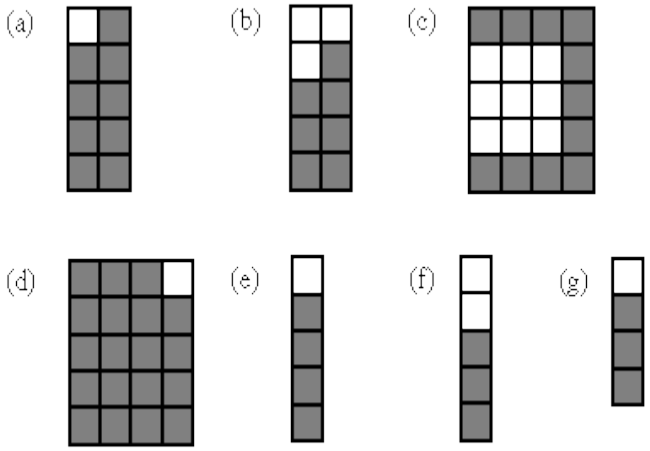

What fraction is coloured?

What percentage?

A=9/10 90% B = ____ C = ___ D= ___ E= ___

F= ___ G =_____

Quick Start Date _____

1. In a bag of apples, there 2 green and 4 red.

If there were 32 apples, how many would be green?

2. Two numbers make 1. One of the numbers is 0.456. What is the other number? _____

3. 3/4 5/8 6/12 7/16

_____< _____ < _____

4. Join the dots to make a quadrilateral with 3 acute angles.

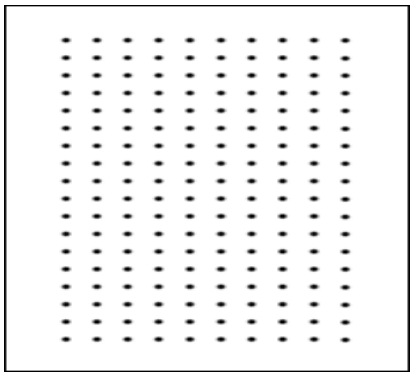

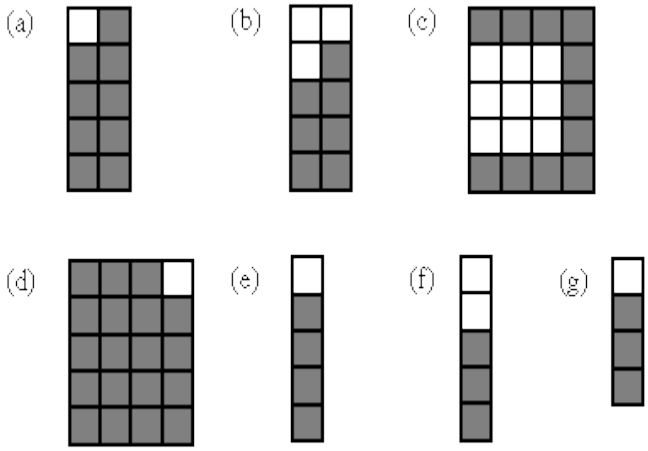

What fraction is coloured?

What percentage?

A=9/10 90% B = ____ C = ___ D= ___ E= ___

F= ___ G =_____

Quick Start

1. 34 x ___ = 340
2. _____ x 1000 = 67
3. _____ x 10 = 20 x 5
4. 4.56 x 100 = _____
5. 78.78 x 1000 = _____
6. 45 x 2 = 45 + _____
7. 81 + 345 = 2 x _____

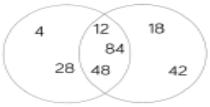

Work out the headings for the Venn diagram.

Add in one more number to each section.

Can you think of a multiple of 6 and 8 that is a square number?

This table shows squared and cubed numbers. Complete the table. Explain the relationships you can see between the numbers.

	3 x 3		3^3		27
		25	5^3		
6^2				6 x 6 x 6	
	4 x 4		4^3		

Place 5 odd and 5 even numbers in the diagram below.

	Not cubed	Cubed
Over 100		
100 or less		

Put at least one number in each section.

Quick Start

1. 34 x ___ = 340
2. _____ x 1000 = 67
3. _____ x 10 = 20 x 5
4. 4.56 x 100 = _____
5. 78.78 x 1000 = _____
6. 45 x 2 = 45 + _____
7. 81 + 345 = 2 x _____

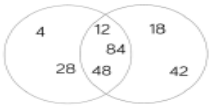

Work out the headings for the Venn diagram.

Add in one more number to each section.

Can you think of a multiple of 6 and 8 that is a square number?

This table shows squared and cubed numbers. Complete the table. Explain the relationships you can see between the numbers.

	3 x 3		3^3		27
		25	5^3		
6^2				6 x 6 x 6	
	4 x 4		4^3		

Place 5 odd and 5 even numbers in the diagram below.

	Not cubed	Cubed
Over 100		
100 or less		

Put at least one number in each section.