Date:

Post-assessment lesson: Numbers to 20

(1) Fill in the **missing numbers.**

	8	9		11	12

(2)

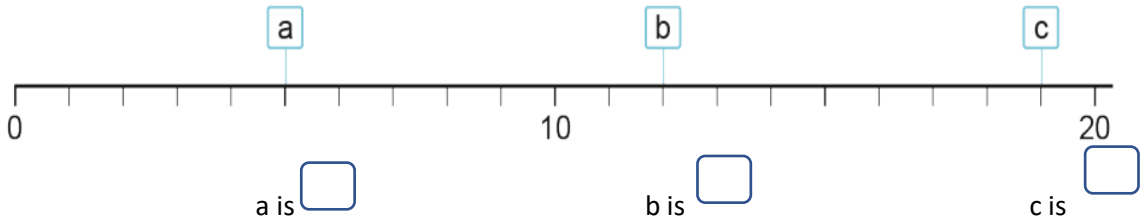

What are the numbers marked **a, b** and **c**?

(3)

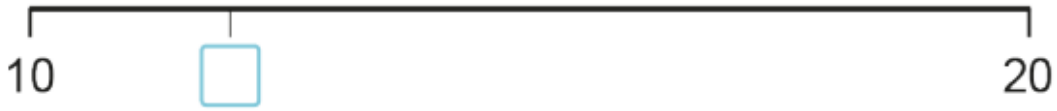

Estimate the **value** of the missing number.

4.

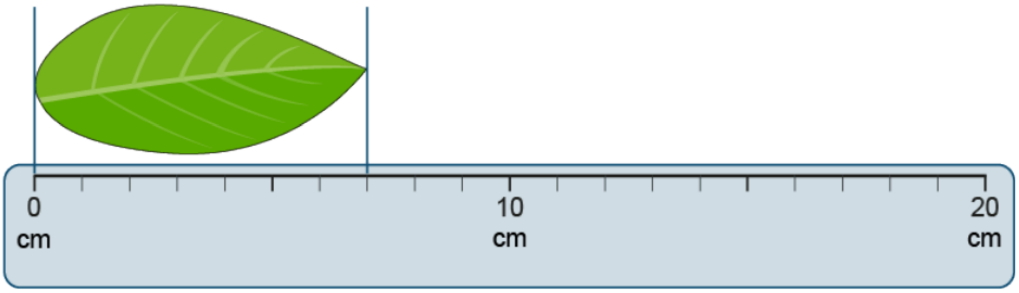

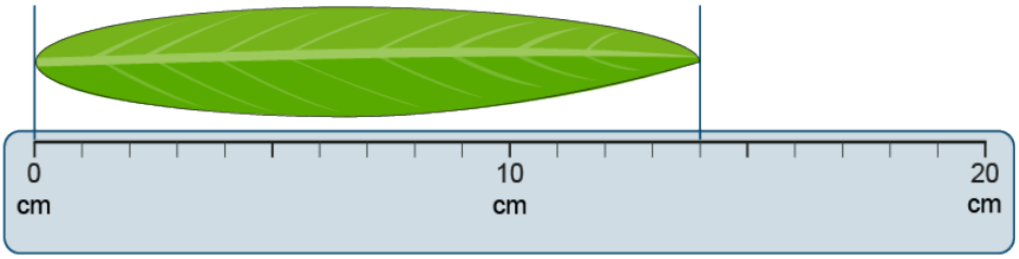

Mia measures 2 different leaves with a ruler. How long is each leaf?

(4) Put these numbers in order: **smallest to largest.**

12 7 9 11

Home Learning

Tuesday Task

Bonds to 20

Fluency: Singapore Bar bonds to 20.

20	
7	

20	
2	

20	
10	

20	
6	

20	
8	

20	
9	

Maths Home Learning

Wednesday Task

Fluency: Draw the numbers out using pictures (e.g. if the number is 12 draw 1 rod of ten and 2 ones or simply 12 circles)

Number:	Picture to show number:
20	
23	
50	
40	
15	
25	

Maths Home Learning

Thursday Task

Fluency: Can you write the number in words and then draw a picture? Look at the example underneath.

Number (2s 5s 10s)	Write the number in words and draw a picture.
20	Twenty 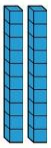
40	
25	
35	
50	
12	